Plate Tectonics

Development of a Theory

Key Concepts

- What is seafloor spreading?
- What evidence is used to support seafloor spreading?

Before You Read

What do you think? Read the two statements below and decide whether you agree or disagree with them. Place an A in the Before column if you agree with the statement or a D if you disagree. After you've read this lesson, reread the statements to see if you have changed your mind.

Before	Statement	After
	3. The seafloor is flat.	
	4. Volcanic activity occurs only on the seafloor.	

Study Coach

Two-Column Notes As you read, organize your notes in two columns. In the left column, write the main idea of each paragraph. In the right column, write details that support each main idea. Review your notes to help you remember the details of the lesson.

Read to Learn

Mapping the Ocean Floor

Scientists began exploring the seafloor in greater detail during the late 1940s. They used a device called an echo sounder to measure the depths of the ocean floor. An echo sounder produces sound waves that travel from a ship to the seafloor. The waves echo, or bounce, off the seafloor and back to the ship. The echo sounder records the time it takes the echo to return. When the ocean is deeper, the time it takes for the sound waves to bounce back is longer. Scientists calculated ocean depths and used these data to create topographic maps of the seafloor.

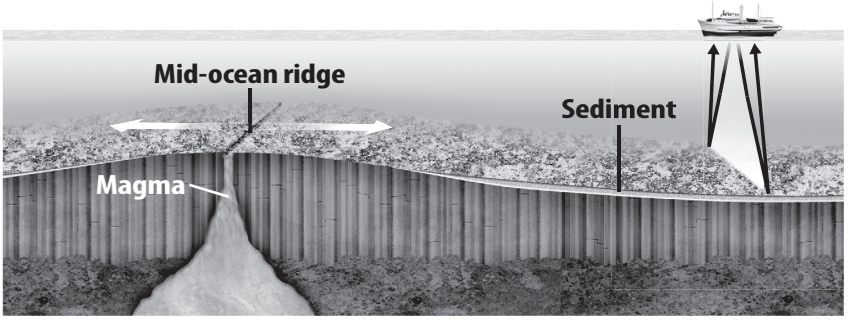

These new topographic maps showed large mountain ranges that stretched for many miles along the seafloor. *The mountain ranges in the middle of the oceans are called* **mid-ocean ridges.** Mid-ocean ridges, shown in the figure below, are much longer than any mountain range on land.

Visual Check

1. Identify Circle the area on the map that shows the mid-ocean ridge.

Copyright © Glencoe/McGraw-Hill, a division of The McGraw-Hill Companies, Inc.

Seafloor Spreading

By the 1960s, scientists had discovered a new process to help explain continental drift. This process is called seafloor spreading. **Seafloor spreading** *is the process by which new oceanic crust forms along a mid-ocean ridge and older oceanic crust moves away from the ridge.*

When the seafloor spreads, Earth's mantle melts and forms magma. The liquid magma is less dense than the solid mantle. The magma rises through cracks in the crust along the mid-ocean ridge. When magma reaches Earth's surface, it is called lava.

As the lava cools and crystallizes on the seafloor, it forms a type of rock called basalt. Oceanic crust is mostly basalt. Because the lava erupts into water, it cools rapidly. The rapidly cooling lava forms rounded structures called pillow lava.

As the seafloor spreads apart, new crust that is forming pushes the older crust away from the mid-ocean ridge. The mid-ocean ridge, at the center of this formation, is shown below. The closer the crust is to a mid-ocean ridge, the younger the oceanic crust is. Scientists concluded that as the seafloor spreads, the continents must be moving. Seafloor spreading is the mechanism that explains Wegener's hypothesis of continental drift.

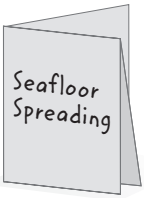

FOLDABLES®

Make a layered book to record your notes and illustrate seafloor spreading.

Key Concept Check

2. Identify What is seafloor spreading?

_____

_____

Visual Check

3.

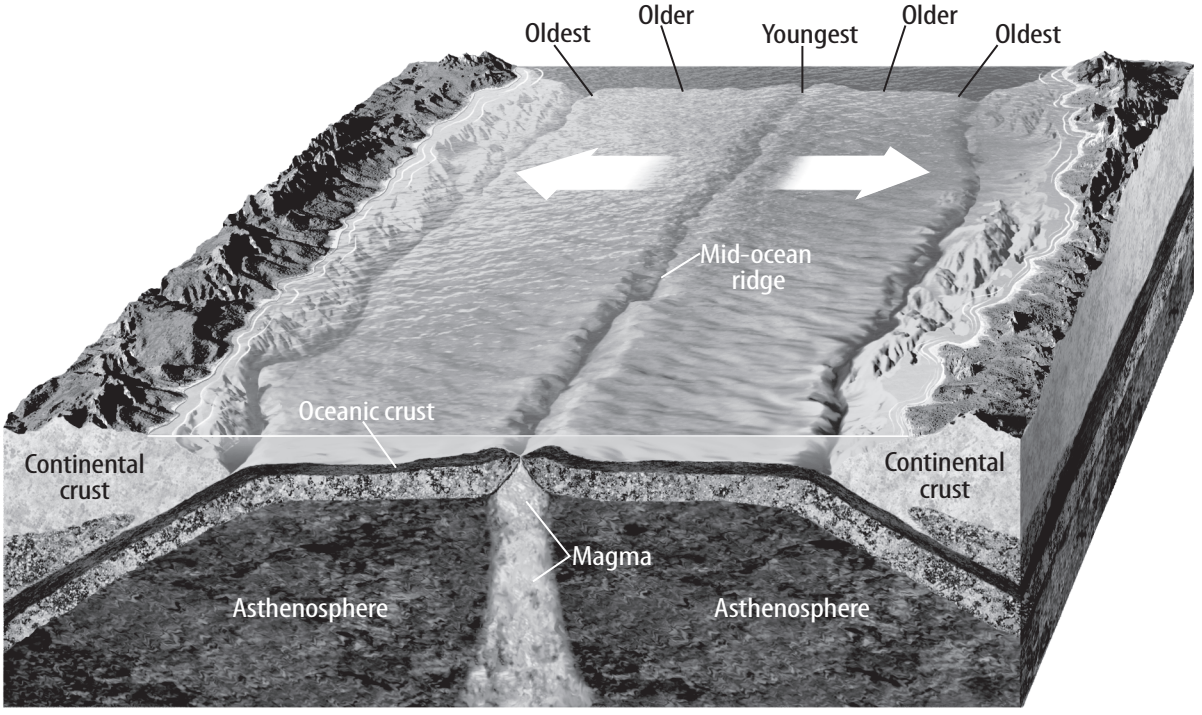

Interpret Propose a pattern that exists in rocks on either side of the mid-ocean ridge.

_____

_____

_____

Copyright © Glencoe/McGraw-Hill, a division of The McGraw-Hill Companies, Inc.

Topography of the Seafloor

What determines the topography of the ocean floor? One factor is seafloor spreading. The rugged mountains that make up the mid-ocean ridge system can form in two different ways. Some form as large amounts of lava erupt from the center of the ridge. That lava cools and builds up around the ridge. Others form as the lava cools and forms new crust that cracks. The rocks move up or down along these cracks and form jagged mountains.

Sediment also determines the topography of the ocean floor. Close to a mid-ocean ridge, the crust is young, and there is not much sediment. However, farther from the ridge, sediment becomes thick enough to make the seafloor smooth. This deep, smooth part of the ocean floor, shown below, is called the abyssal (uh BIH sul) plain.

Reading Check

4. Describe How do mountains form along a mid-ocean ridge?

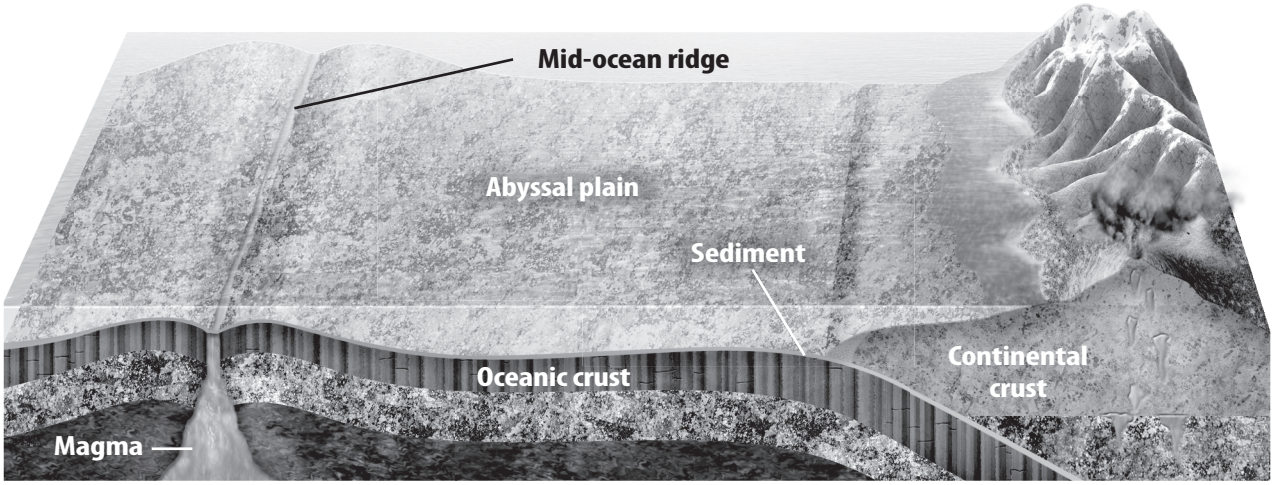

Visual Check

5. Compare the topography of a mid-ocean ridge to an abyssal plain.

Moving Continents Around

The theory of seafloor spreading provides a way to explain how continents move. Continents do not move through the solid mantle or the seafloor. However, seafloor spreading suggests that continents move as the seafloor spreads along a mid-ocean ridge.

Development of a Theory

Just as evidence was needed to support continental drift, evidence was needed to support seafloor spreading. Some of the evidence to support seafloor spreading came from rocks on the ocean floor that were not covered with sediment. Scientists studied the magnetic signatures of minerals in these rocks. They discovered two important things. First, Earth's magnetic field changes. Second, these changes appear in rocks that make up the ocean floor.

Reading Check

6. Identify What evidence supports seafloor spreading?

Copyright © Glencoe/McGraw-Hill, a division of The McGraw-Hill Companies, Inc.

Magnetic Reversals

Earth's iron-rich, liquid outer core is like a giant magnet that creates Earth's magnetic field. The direction of this magnetic field is not always the same. Today's magnetic field is described as having normal polarity. **Normal polarity** *is a state in which magnetized objects, such as compass needles, will orient themselves to point north.*

Sometimes a **magnetic reversal** *occurs and the magnetic field reverses direction.* The opposite of normal polarity is reversed polarity. **Reversed polarity** *is a state in which magnetized objects reverse direction and orient themselves to point south.*

Magnetic reversals have occurred hundreds of times in Earth's past. They occur every few hundred thousand to every few million years.

Reading Check

7. Identify Does Earth's magnetic field currently have normal or reversed polarity?

_____

Rocks Reveal Magnetic Signature

Ocean crust contains large amounts of basalt. Basalt contains iron-rich minerals that are magnetic. Each mineral acts like a small magnet. The figure below shows how magnetic minerals align themselves with Earth's magnetic field. When lava erupts along a mid-ocean ridge, it cools, crystallizes, and permanently records the direction of Earth's magnetic field at the time of the eruption. Scientists have discovered parallel patterns in the magnetic signature of rocks on either side of mid-ocean ridges. For example, in the figure below, notice the normal pattern exists closest to either side of the mid-ocean ridge. Likewise, the reversed polarity pattern exists at about the same distance on either side of the mid-ocean ridge.

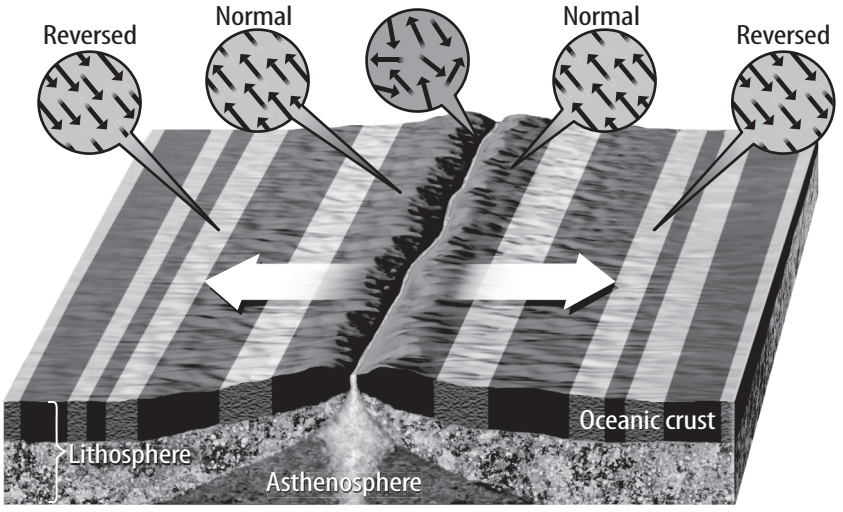

Visual Check

8. Describe the pattern in the magnetic stripes shown in the image to the left.

_____

_____

Copyright © Glencoe/McGraw-Hill, a division of The McGraw-Hill Companies, Inc.

Evidence to Support the Theory

To support the theory of seafloor spreading, scientists collected data about the magnetic minerals in rocks from the seafloor. They used a magnetometer (mag nuh TAH muh tur) to measure and record the magnetic signature of these rocks. The data collected showed parallel magnetic stripes on either side of the mid-ocean ridge, as shown below. What do these stripes mean?

Reading Check

9. Discuss How do magnetic minerals help support the theory of seafloor spreading?

_____

_____

_____

Each pair of magnetic stripes is similar in composition, age, and magnetic character. Each stripe also records whether Earth's magnetic field was in a period of normal or reversed polarity when the crust formed. Notice that the stripes on either side of the ridge are the same. This pattern supports the idea that ocean crust forms along mid-ocean ridges and is carried away from the center of the ridges.

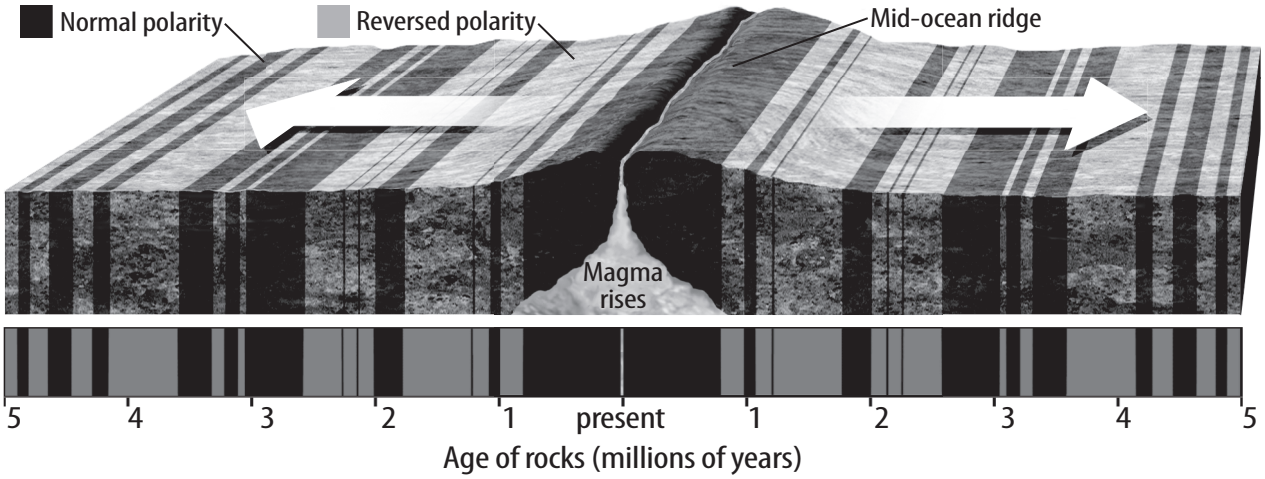

Visual Check

10. Determine What was the polarity of Earth's magnetic field 4 million years ago?

_____

Other measurements made on the seafloor confirm seafloor spreading. Scientists drilled holes in the seafloor and measured the temperature below the surface. These temperatures show how much thermal energy leaves Earth. Scientists discovered that more thermal energy leaves Earth near mid-ocean ridges than is released from beneath abyssal plains. In addition, studies of sediment show that sediment closest to a mid-ocean ridge is younger and thinner than sediment farther away from the ridge.

Reading Check

11. Locate Where does more thermal energy leave Earth—near mid-ocean ridges or beneath abyssal plains?

_____

Copyright © Glencoe/McGraw-Hill, a division of The McGraw-Hill Companies, Inc.

Mini Glossary

magnetic reversal: when a magnetic field reverses direction

mid-ocean ridge: a mountain range in the middle of the ocean

normal polarity: a state in which magnetized objects, such as compass needles, will orient themselves to point north

reversed polarity: a state in which magnetized objects reverse direction and orient themselves to point south

seafloor spreading: the process by which new oceanic crust forms along a mid-ocean ridge and older oceanic crust moves away from the ridge

1. Review the terms and their definitions in the Mini Glossary. Write one or two original sentences to explain seafloor spreading.

_____

_____

2. Use words from the word bank to complete the events chain. Use each word only once.

crust **lava** **mid-ocean ridge** **new** **oceanic** **old** **vents**

Magma rises through cracks in the _____ along a _____.

↓

_____ erupts from volcanic _____ in the ridge.

↓

Lava cools and hardens to form new _____ crust.

↓

_____ ocean crust pushes _____ crust away from the ridge.

3. What is the difference between normal polarity and reversed polarity?

_____

_____

What do you think NOW?

Reread the statements at the beginning of the lesson. Fill in the After column with an A if you agree with the statement or a D if you disagree. Did you change your mind?

ConnectED

Log on to ConnectED.mcgraw-hill.com and access your textbook to find this lesson's resources.

END OF LESSON

Copyright © Glencoe/McGraw-Hill, a division of The McGraw-Hill Companies, Inc.